Series **E1GFH/2**

Set No. 1

प्रश्न-पत्र कोड
Q.P. Code **61/2/1**

अनुक्रमांक / Roll No.

परीक्षार्थी प्रश्न-पत्र कोड को उत्तर-पुस्तिका के मुख-पृष्ठ पर अवश्य लिखें।
Candidates must write the Q.P. Code on the title page of the answer-book.

इतिहास
HISTORY

निर्धारित समय : 3 घण्टे — *अधिकतम अंक : 80*

Time allowed : 3 hours — *Maximum Marks : 80*

	नोट		NOTE
(I)	कृपया जाँच कर लें कि इस प्रश्न-पत्र में मुद्रित पृष्ठ 32 (**मानचित्र** सहित) हैं।	(I)	Please check that this question paper contains **32** printed pages (Including **Map**).
(II)	प्रश्न-पत्र में दाहिने हाथ की ओर दिए गए प्रश्न-पत्र कोड को परीक्षार्थी उत्तर-पुस्तिका के मुख-पृष्ठ पर लिखें।	(II)	Q.P. Code given on the right hand side of the question paper should be written on the title page of the answer-book by the candidate.
(III)	कृपया जाँच कर लें कि इस प्रश्न-पत्र में **34** प्रश्न हैं।	(III)	Please check that this question paper contains **34** questions.
(IV)	**कृपया प्रश्न का उत्तर लिखना शुरू करने से पहले, उत्तर-पुस्तिका में प्रश्न का क्रमांक अवश्य लिखें।**	(IV)	**Please write down the serial number of the question in the answer-book before attempting it.**
(V)	इस प्रश्न-पत्र को पढ़ने के लिए 15 मिनट का समय दिया गया है। प्रश्न-पत्र का वितरण पूर्वाह्न में 10.15 बजे किया जाएगा। 10.15 बजे से 10.30 बजे तक परीक्षार्थी केवल प्रश्न-पत्र को पढ़ेंगे और इस अवधि के दौरान वे उत्तर-पुस्तिका पर कोई उत्तर नहीं लिखेंगे।	(V)	15 minute time has been allotted to read this question paper. The question paper will be distributed at 10.15 a.m. From 10.15 a.m. to 10.30 a.m., the candidates will read the question paper only and will not write any answer on the answer-book during this period.

Get More Learning Materials Here : CLICK HERE www.studentbro.in

सामान्य निर्देश :

निम्नलिखित निर्देशों को बहुत सावधानी से पढ़िए और उनका पालन कीजिए :

(i) *इस प्रश्न-पत्र में* ***34*** *प्रश्न हैं ।* ***सभी*** *प्रश्न अनिवार्य हैं ।*

(ii) *प्रश्न-पत्र* ***पांच*** *खण्डों में विभाजित है – खण्ड* ***क, ख, ग, घ*** *तथा* ***ङ*** *।*

(iii) ***खण्ड–क*** *– प्रश्न संख्या* ***1*** *से* ***21*** *तक बहुविकल्पीय प्रश्न हैं ।*

(iv) ***खण्ड–ख*** *– प्रश्न संख्या* ***22*** *से* ***27*** *तक लघु उत्तरीय प्रकार के* ***तीन–तीन*** *अंकों के प्रश्न हैं । प्रत्येक प्रश्न का उत्तर* ***60*** *से* ***80*** *शब्दों की शब्द सीमा में लिखा जाना चाहिए ।*

(v) ***खण्ड–ग*** *– प्रश्न संख्या* ***28*** *से* ***30*** *दीर्घ उत्तरीय प्रकार के* ***आठ–आठ*** *अंकों के प्रश्न हैं । प्रत्येक प्रश्न का उत्तर* ***300*** *से* ***350*** *शब्दों की शब्द सीमा में लिखा जाना चाहिए ।*

(vi) ***खण्ड–घ*** *– प्रश्न संख्या* ***31*** *से* ***33*** *स्रोत आधारित प्रश्न, जिनमें* ***तीन*** *उपप्रश्न हैं, प्रत्येक* ***चार–चार*** *अंकों के प्रश्न हैं ।*

(vii) ***खण्ड–ङ*** *– प्रश्न संख्या* ***34*** *मानचित्र आधारित* ***पाँच*** *अंकों का प्रश्न है जिसमें महत्वपूर्ण परीक्षण, वस्तुओं की पहचान और स्थान शामिल हैं । इस मानचित्र को उत्तर-पुस्तिका के साथ संलग्न करें ।*

(viii) *प्रश्न-पत्र में कोई समग्र विकल्प नहीं है । यद्यपि कुछ प्रश्नों में आंतरिक विकल्प का प्रावधान दिया गया है । इन प्रश्नों में से केवल* ***एक*** *ही विकल्प का उत्तर लिखा जाए ।*

(ix) *इसके अतिरिक्त, प्रत्येक खण्ड एवं प्रश्नों के साथ, जहाँ आवश्यक हैं, निर्देश दिए गए हैं ।*

Get More Learning Materials Here : CLICK HERE www.studentbro.in

General Instructions :

Read the following instructions carefully and follow them :

(i) *This question paper contains **34** questions. **All** questions are compulsory.*

(ii) *Question paper is divided into **FIVE** Sections – Section **A, B, C, D & E**.*

(iii) *In **Section A** – Question Nos. **1** to **21** are Multiple Choice Questions (MCQ) type questions.*

(iv) *In **Section B** – Question Nos. **22** to **27** are Short Answer (SA) type questions, carrying **3** marks each. Answer to these questions should not exceed **60 to 80** words.*

(v) *In **Section C** – Question Nos. **28** to **30** are Long Answer (LA) type questions, carrying **8** marks each. Answer to these questions should not exceed **300 to 350** words.*

(vi) *In **Section D** – Question Nos. **31** to **33** are Source Based questions with **three** sub questions are of **4** marks each.*

(vii) *In **Section E** – Question No. **34** is Map based question, carrying **5** marks that includes the identification and location of significant test items. Attach the map with the answer book.*

(viii) *There is no overall choice in the question paper. However, an internal choice has been provided in few questions. Only **one** of the choices in such questions has to be attempted.*

(ix) *In addition to this, separate instructions are given with each section and question, wherever necessary.*

Get More Learning Materials Here : CLICK HERE www.studentbro.in

खण्ड – क

(बहुविकल्पीय प्रकार के प्रश्न) **21 × 1 = 21**

1. निम्नलिखित में से रानी प्रभावती किस राजवंश की थीं ? **1**

(A) गुप्त (B) मौर्य

(C) कुषाण (D) वाकाटक

2. निम्नलिखित में से कौन सा युग्म सही है ? **1**

सूची-I		**सूची-II**
(हड़प्पा पुरास्थल)		**(आज की अवस्थिति)**
i. मांडा	–	उत्तर प्रदेश
ii. राखीगढ़ी	–	सिंध
iii. नागेश्वर	–	गुजरात
iv. कालीबंगा	–	राजस्थान

विकल्प :

(A) ii और iv

(B) i और iv

(C) ii और iii

(D) iii और iv

3. निम्नलिखित में से कौन सा भारत के राजवंशों का सही कालानुक्रमिक क्रम है ? **1**

(A) कुषाण, मौर्य और गुप्त (B) मौर्य, गुप्त और शक

(C) मौर्य, शक और गुप्त (D) गुप्त, शक और मौर्य

Get More Learning Materials Here : CLICK HERE www.studentbro.in

SECTION – A

(Multiple Choice Type Questions) **21 × 1 = 21**

1. Which of the following dynasties queen Prabhavati belonged to ? **1**

(A) Gupta (B) Maurya

(C) Kushana (D) Vakataka

2. Which of the following pairs is correctly matched ? **1**

List-I (Harappan Site)		**List-II (Location)**
i. Manda	–	Uttar Pradesh
ii. Rakhigarhi	–	Sindh
iii. Nageshwar	–	Gujarat
iv. Kalibanga	–	Rajasthan

Options :

(A) ii and iv

(B) i and iv

(C) ii and iii

(D) iii and iv

3. Which of the following is the correct chronological sequence of the ruling dynasties of India ? **1**

(A) Kushans, Mauryas and Guptas

(B) Mauryas, Guptas and Shakas

(C) Mauryas, Shakas and Guptas

(D) Guptas, Shakas and Mauryas

Get More Learning Materials Here : CLICK HERE www.studentbro.in

4.

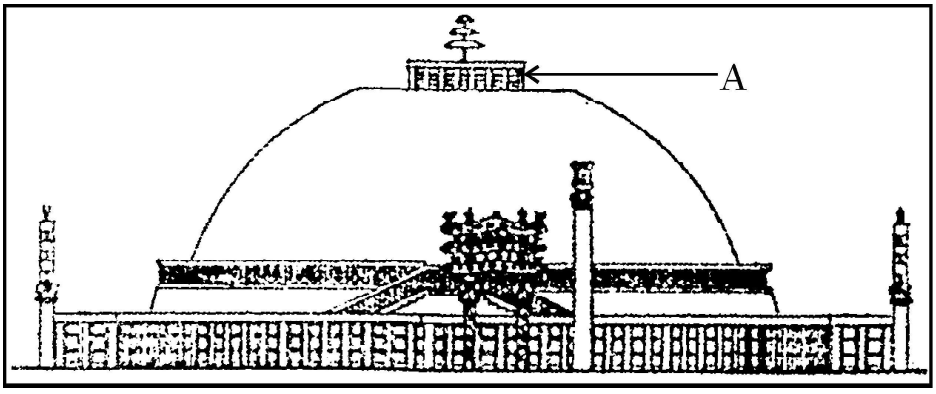

निम्नलिखित विकल्पों में से साँची स्तूप की संरचनात्मक विशेषता जो A से अंकित की गई है की पहचान कीजिए : 1

(A) हरमिका (B) अंडा

(C) यश्ति (D) छतरी

नोट : निम्नलिखित प्रश्न दृष्टिबाधित परीक्षार्थियों के लिए प्रश्न संख्या 4 के स्थान पर हैं :

निम्नलिखित में से किस स्थान पर बुद्ध ने अपना पहला उपदेश दिया ?

(A) लुम्बिनी (B) सारनाथ

(C) कुशीनगर (D) बोधगया

5. निम्नलिखित में से किस देश से 'दुआर्ते बारबोसा' संबंधित था ? 1

(A) रूस (B) पुर्तगाल

(C) स्पेन (D) फ्रांस

Get More Learning Materials Here : CLICK HERE www.studentbro.in

4.

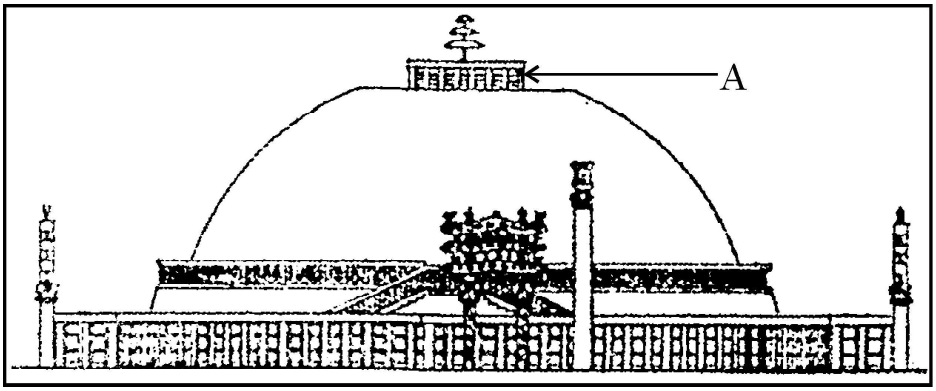

Look at the figure given below and identify the structural feature marked as 'A' of the Sanchi stupa from the following options : **1**

(A) Harmika (B) Anda

(C) Yashti (D) Chhatri

Note : The following question is for the Visually Impaired Candidates in lieu of Q. No. 4.

In which of the following places Buddha gave his first Sermon ?

(A) Lumbini (B) Sarnath

(C) Kushinagar (D) Bodhgaya

5. Which of the following countries 'Duarte Barbosa' belonged to ? **1**

(A) Russia (B) Portugal

(C) Spain (D) France

Get More Learning Materials Here : CLICK HERE www.studentbro.in

6. मध्यकालीन भारत के नाथ सम्प्रदाय के संबंध में निम्नलिखित में से कौन सा कथन सही नहीं है ? 1

(A) नाथ सम्प्रदाय मुख्यतः कारीगर समूहों का था ।

(B) यह सामान्य भाषा में अपने विचार रखते थे ।

(C) ये भक्त लोग उत्तर भारत के थे ।

(D) अमीर खुसरो इस सम्प्रदाय में से एक प्रमुख थे ।

7. विजयनगर का नाम हम्पी क्यों पड़ा ? निम्नलिखित में से उपयुक्त विकल्प का चयन कीजिए : 1

(A) यह नाम कृष्णदेव राय ने विजयनगर को दिया था ।

(B) यह नाम कॉलिन मैकेन्जी, जो एक पुराविद् थे, द्वारा लिया गया था ।

(C) यह नाम स्थानीय देवी पम्पादेवी से लिया गया था ।

(D) यह नाम विठ्ठल और विरूपक्ष देवताओं को समर्पित था ।

8. निम्नलिखित को सुमेलित कीजिए : 1

सूची-I (मुगल साम्राज्य में भूमि)		सूची-II (विशेषता)	
i.	पोलज	a.	सदैव खेती की गई जमीन
ii.	परौती	b.	तीन या चार साल के लिए परती जमीन
iii.	चचर	c.	एक साल के लिए परती जमीन
iv.	बंजर	d.	पाँच साल से खेती न की गई जमीन

विकल्प :

	i	ii	iii	iv
(A)	a	c	b	d
(B)	b	c	d	a
(C)	c	d	a	b
(D)	d	c	b	a

Get More Learning Materials Here : CLICK HERE www.studentbro.in

6. Which of the following statements regarding 'Nath' sect of Medieval India is NOT correct ? **1**

(A) Nath sect mostly came from artisans groups.

(B) They expressed themselves in common language.

(C) They were the devotional people from north India.

(D) Amir Khusro was the prominent one from this sect.

7. Why was Vijayanagar named as Hampi ? Select the appropriate option from the following : **1**

(A) This name was given by Krishnadeva Raya to Vijaynagar.

(B) This name was derived by Colin Meckenzie, an antiquarian.

(C) This name was derived from the local goddess named Pampadevi.

(D) This name was devoted to Vithhla and Virupaksha deities.

8. Match the following : **1**

List-I (Lands in Mughal Empire)		**List-II (Features)**	
i.	Polaj	a.	Land always being cultivated
ii.	Parauti	b.	Land fallow for three to four years
iii.	Chachhar	c.	Land fallow a year
iv.	Banjar	d.	Land uncultivated for five years

Options :

	i	**ii**	**iii**	**iv**
(A)	a	c	b	d
(B)	b	c	d	a
(C)	c	d	a	b
(D)	d	c	b	a

Get More Learning Materials Here : CLICK HERE www.studentbro.in

9. निम्नलिखित को कालानुक्रमिक क्रम में व्यवस्थित कीजिए और सही विकल्प का चयन कीजिए : 1

I. संथाल विद्रोह

II. दक्कन के गाँवों में दंगे

III. बंगाल में इस्तमरारी बंदोबस्त

IV. बॉम्बे दक्कन में पहला राजस्व बंदोबस्त

विकल्प :

(A) I, II, III और IV

(B) II, III, IV और I

(C) III, IV, I और II

(D) IV, I, II और III

10. दी गई जानकारी को पढ़िए और निम्नलिखित विकल्पों में से 1857 के नेता को पहचानिए : 1

- अवध का नवाब
- उसको गद्दी से उतार कर कलकत्ता निर्वासित कर दिया गया ।
- अंग्रेजों ने उसे अलोकप्रिय शासक माना जो गलत था ।

विकल्प :

(A) बिरजिस क़द्र

(B) शाह आलम

(C) वाज़िद अली शाह

(D) बहादुर शाह

11. निम्नलिखित में से किसने संविधान सभा में महिलाओं के लिए न आरक्षण और न पृथक निर्वाचन बल्कि न्याय की माँग की ? 1

(A) मालती चौधरी

(B) हंसा मेहता

(C) बेगम एज़ाज़ रसूल

(D) राजकुमारी अमृत कौर

Get More Learning Materials Here : CLICK HERE www.studentbro.in

9. Arrange the following in chronological order and select the correct order from the following options : **1**

I. Santhal Rebellion

II. Riots in Deccan Villages

III. Permanent Settlement in Bengal

IV. First Revenue Settlement in Bombay Deccan

Options :

(A) I, II, III and IV

(B) II, III, IV and I

(C) III, IV, I and II

(D) IV, I, II and III

10. Read the given information and identify the leader of 1857 Revolt from the following options : **1**

- Nawab of Awadh
- Was dethroned and exiled to Calcutta
- British wrongly assumed him as unpopular ruler

Options :

(A) Birjis Qadr

(B) Shah Alam

(C) Wajid Ali Shah

(D) Bahadur Shah

11. Who among the following demanded justice for women, not reserved seats or separate electorates in the Constituent Assembly ? **1**

(A) Malti Chaudhary

(B) Hansa Mehta

(C) Begum Aizaz Rasul

(D) Rajkumari Amrit Kaur

Get More Learning Materials Here : CLICK HERE www.studentbro.in

12. नीचे दो कथन दिए गए हैं, एक अभिकथन (A) और दूसरा कारण (R) : 1

अभिकथन (A) : 1929 में कांग्रेस का लाहौर अधिवेशन महत्वपूर्ण था ।

कारण (R) : 'पूर्ण स्वराज' या 'पूर्ण स्वतंत्रता' के प्रति प्रतिबद्धता की घोषणा पारित की गई थी ।

(A) (A) और (R) दोनों सही हैं और (R) (A) का सही स्पष्टीकरण है ।

(B) (A) और (R) दोनों सही हैं और (R) (A) का सही स्पष्टीकरण नहीं है ।

(C) (A) सही है, लेकिन (R) सही नहीं है ।

(D) (R) सही है, लेकिन (A) सही नहीं है ।

13. निम्नलिखित में से कौन सा विकल्प सुमेलित है ? 1

	(प्रथम सहस्राब्दी विचारक)		**(देश)**
(A)	जरथुस्त्र	–	ईरान
(B)	खुंगत्सी	–	जापान
(C)	सुकरात	–	रोम
(D)	महावीर	–	श्रीलंका

14. हड़प्पा के निम्नलिखित क्षेत्रों में से किस एक को 'गणेश्वर–जोधपुर संस्कृति' कहा जाता था ? 1

(A) नागेश्वर (B) खेतड़ी

(C) आमरी (D) चन्हूदड़ो

Get More Learning Materials Here : CLICK HERE www.studentbro.in

12. Given below are two statements, one labelled as Assertion (A) and other labelled as Reason (R) : **1**

Assertion (A) : Lahore session of Congress in 1929 was significant.

Reason (R) : Proclamation of commitment to 'Poorna Swaraj' or complete independence was passed.

(A) Both (A) and (R) are correct and (R) is the correct explanation of (A).

(B) Both (A) and (R) are correct and (R) is not the correct explanation of (A).

(C) (A) is correct and (R) is not correct.

(D) (R) is correct and (A) is not correct.

13. Which of the following is correctly matched ? **1**

(First Millennium Thinker)		**(Country they Belonged)**
(A) Zarathustra	–	Iran
(B) Kungzi	–	Japan
(C) Socrates	–	Rome
(D) Mahavira	–	Sri Lanka

14. Which one of the following regions of Harappa was called as 'Ganeshwar Jodhpur Culture' ? **1**

(A) Nageshwar (B) Khetri

(C) Amri (D) Chanhudaro

Get More Learning Materials Here : CLICK HERE www.studentbro.in

15. वैदिक परंपरा के संबंध में निम्नलिखित कथनों में से कौन सा सही नहीं है ? 1

(A) प्रारंभिक वैदिक परंपरा को 1000 ई.पू. से 1600 ई. के बीच संकलित किया गया ।

(B) ऋग्वेद में अग्नि, इंद्र और सोम की स्तुति में भजन शामिल है ।

(C) राजसूय और अश्वमेध यज्ञ राजाओं द्वारा करवाए जाते थे ।

(D) उपनिषद में कई वैदिक विचार मिलते हैं ।

16. निम्नलिखित का सही मिलान कीजिए : 1

	सूची-I (पंथ)		सूची-II (संत)
a.	अलवार	1.	गुरु गोबिंद सिंह
b.	नयनार	2.	अंडाल
c.	सूफीवाद	3.	कराईक्काल अम्मीयार
d.	सिख धर्म	4.	बाबा फरीद

विकल्प :

	a	b	c	d
(A)	1	3	2	4
(B)	1	2	3	4
(C)	2	3	4	1
(D)	4	2	3	1

17. निम्नलिखित में से कौन सा युग्म सही है ? 1

	(राज्य)		(1857 के विद्रोह के नेता)
(A)	कानपुर	:	तात्यां तोपे
(B)	मध्य प्रदेश	:	शाहमल
(C)	बिहार	:	कुँवर सिंह
(D)	उत्तर प्रदेश	:	गोनू

Get More Learning Materials Here : CLICK HERE www.studentbro.in

15. Which one of the following statements regarding the Vedic tradition is incorrect ? **1**

(A) The early Vedic tradition was compiled between BC E. 1000 to 1600 CE.

(B) The Rigveda consists of hymns in praise of Agni, Indra and Soma

(C) The Rajasuya and Ashvamedha Yajnas were performed by Kings

(D) Many Vedic ideas were found in the Upanishads.

16. Match the following : **1**

	List-I (Cult)		**List-II (Saints)**
a.	Alvar	1.	Guru Gobind Singh
b.	Nayanar	2.	Andal
c.	Sufism	3.	Karaikkel-Ammaiyaar
d.	Sikhism	4.	Baba Farid

Options :

	a	**b**	**c**	**d**
(A)	1	3	2	4
(B)	1	2	3	4
(C)	2	3	4	1
(D)	4	2	3	1

17. Which of the following pairs is correctly matched ? **1**

	(State)		**(Leader of 1857 Revolt)**
(A)	Kanpur	:	Tantya Tope
(B)	Madhya Pradesh	:	Shahmal
(C)	Bihar	:	Kunwar Singh
(D)	Uttar Pradesh	:	Gonoo

Get More Learning Materials Here : CLICK HERE www.studentbro.in

18. आइन-ए-अकबरी के बारे में निम्नलिखित में से कौन सी जानकारियाँ सही हैं ? 1

I. यह अब्दुल राजी द्वारा अरबी भाषा में लिखा गया ।

II. मंजिल आबादी, शाही घराने के रखरखाव से संबंधित है ।

III. सिपाह-आबादी, सैन्य और नागरिक प्रशासन से संबंधित है ।

IV. मुल्क-आबादी, साम्राज्य के वित्तीय पक्ष से संबंधित है ।

विकल्प :

(A) II, III और IV (B) III, IV और I

(C) IV, I और II (D) I, II और III

19. नीचे दो कथन दिए गए हैं, एक अभिकथन (A) और दूसरा कारण (R) है : 1

अभिकथन (A) : जमींदारों ने बंगाल में इस्तमरारी बंदोबस्त के राजस्व को भुगतान करने में चूक की ।

कारण (R) : कृषि की उपजों की कीमतें निम्न थीं ।

(A) (A) और (R) दोनों सही हैं और (R) (A) का सही स्पष्टीकरण है ।

(B) (A) और (R) दोनों सही हैं और (R) (A) का सही स्पष्टीकरण नहीं है ।

(C) (A) सही है, लेकिन (R) सही नहीं है ।

(D) (R) सही है, लेकिन (A) सही नहीं है ।

20. निम्नलिखित में से संविधान सभा में किसने प्रस्तावित किया था कि 'भारत का राष्ट्रीय ध्वज समान अनुपात में केसरिया, सफेद और गहरे हरे रंग का क्षैतिज तिरंगा' होगा ? 1

(A) राजेन्द्र प्रसाद (B) जवाहरलाल नेहरू

(C) महात्मा गांधी (D) के.एम. मुंशी

21. निम्नलिखित यात्रियों में से कौन पुर्तगाल से था ? 1

(A) एंटोनियो मोनसेराट (B) डोमिंगो पेस

(C) पीटर मुंडी (D) फ्रास्वां बर्नियर

Get More Learning Materials Here : CLICK HERE www.studentbro.in

18. Which of the following informations are correct about Ain-i-Akbari ? **1**

I. Written by Abdul Razi in Arabic language.

II. Manzil-abadi, concerns the imperial household

III. Sipah-abadi, covers the military and civil administration.

IV. Mulk-abadi, deals with the fiscal side of the empire.

Options :

(A) II, III and IV (B) III, IV and I

(C) IV, I and II (D) I, II and III

19. Given below are two statements, one labelled as Assertion (A) and other labelled as Reason (R) : **1**

Assertion (A) : Zamindars defaulted on payments in the Permanent Settlement.

Reason (R) : Prices of the agricultural produce were low.

(A) (A) and (R) are correct and (R) is the correct explanation of (A).

(B) (A) and (R) are correct and (R) is not correct explanation of (A).

(C) (A) is correct but (R) is not correct.

(D) (R) is correct but (A) is not correct.

20. Who among the following in the Constituent Assembly proposed 'horizontal tricolour National flag of saffron, white and green in equal proportion' ? **1**

(A) Rajendra Prasad (B) Jawahar Lal Nehru

(C) Mahatma Gandhi (D) K.M. Munshi

21. Who among the following travellers was from Portugal ? **1**

(A) Antonio Monserrate (B) Domingo Paes

(C) Peter Mundy (D) Francois Bernier

Get More Learning Materials Here : CLICK HERE www.studentbro.in

खण्ड – ख

(लघु उत्तरीय प्रकार के प्रश्न) **6 × 3 = 18**

22. 'मोहनजोदड़ो एक सुनियोजित शहरी केन्द्र था।' उपयुक्त तर्कों सहित इस कथन की पुष्टि कीजिए। **3**

23. (a) बौद्ध धर्म की मुख्य शिक्षाओं का वर्णन कीजिए। **3**

अथवा

(b) जैन धर्म की शिक्षाओं का वर्णन कीजिए। **3**

24. 'कबीर एक ऐसे संत के रूप में जाने जाते हैं जिनके दर्शन ने भक्ति आंदोलन को अत्यधिक प्रभावित किया।' उपयुक्त बिंदुओं द्वारा कथन को न्यायसंगत ठहराइये। **3**

25. (a) जमीन से मिलने वाला राजस्व मुगल साम्राज्य की आर्थिक बुनियाद किस प्रकार था ? उदाहरणों सहित स्पष्ट कीजिए। **3**

अथवा

(b) मुगल ग्रामीण समाज में गाँव पंचायतों की भूमिका को स्पष्ट कीजिए। **3**

26. 1857 के विद्रोहियों ने एकता पर जोर किस प्रकार दिया ? उदाहरणों सहित स्पष्ट कीजिए। **3**

27. संविधान सभा में मजबूत केन्द्र के पक्ष में दिए गए तर्कों की व्याख्या कीजिए। **3**

Get More Learning Materials Here : CLICK HERE www.studentbro.in

SECTION – B

(Short Answer Type Questions) **6 × 3 = 18**

22. 'Mohenjodaro was a planned Urban Centre.' Support the statement with suitable arguments. **3**

23. (a) Describe the main teachings of Buddhism. **3**

OR

(b) Describe the teachings of Jainism. **3**

24. 'Kabir is known as one of the saints whose philosophy has greatly influenced the Bhakti Movement.' Justify the statement with suitable points. **3**

25. (a) How revenue from the land was the economic mainstay of the Mughal Empire ? Explain with examples. **3**

OR

(b) Explain the role of village panchayats in the Mughal rural society. **3**

26. How did the rebels of 1857 give emphasis on the vision of unity ? Explain with examples. **3**

27. Explain the arguments given in favour of strong Centre in the Constituent Assembly. **3**

Get More Learning Materials Here : CLICK HERE www.studentbro.in

खण्ड – ग

(दीर्घ उत्तरीय प्रकार के प्रश्न) $3 \times 8 = 24$

28. (a) मौर्य काल के अभिलेखों का अर्थ कैसे निकाला गया ? अभिलेखों की सीमाओं की व्याख्या कीजिए। **2 + 6 = 8**

अथवा

(b) इतिहासकारों को मौर्य काल के बारे में कैसे पता चलता है ? मौर्य साम्राज्य की प्रशासनिक संरचना की व्याख्या कीजिए । **4 + 4 = 8**

29. (a) विजयनगर साम्राज्य के धार्मिक केन्द्र की विशेषताओं का विश्लेषण कीजिए। **8**

अथवा

(b) 'महानवमी डिब्बा' की स्थापत्य और अनुष्ठानिक विशेषताओं की परख कीजिए। **8**

30. (a) गांधीजी का 'नमक सत्याग्रह' कैसे अंग्रेजों के विरोध में अखिल भारतीय अभियान बन गया ? उदाहरणों सहित स्पष्ट कीजिए । **8**

अथवा

(b) "1857 के विद्रोह के बाद पहली बार 'असहयोग आंदोलन' के परिणामस्वरूप ब्रिटिश राज की नींव हिल गई।" इस कथन को उदाहरणों सहित स्पष्ट कीजिए। **8**

Get More Learning Materials Here : CLICK HERE www.studentbro.in

SECTION – C

(Long Answer Type Questions) **3 × 8 = 24**

28. (a) How were the inscriptions of Maurya period deciphered ? Explain the limitations of epigraphy. **2 + 6 = 8**

OR

(b) How do Historians come to know about Maurya period ? Explain the administrative structure of Mauryan empire. **4 + 4 = 8**

29. (a) Analyse the features of the sacred centre of 'Vijaynagar Empire'. **8**

OR

(b) Examine the architectural and ritual features of 'Mahanavmi Dibba'. **8**

30. (a) How did 'Salt Satyagraha' of Gandhiji become the All-India campaign in opposition to the British ? Explain with examples. **8**

OR

(b) "As a consequence of the Non-cooperation Movement the British Raj was shaken to its foundation for the first time since the Revolt of 1857." Explain the statement with examples. **8**

Get More Learning Materials Here : CLICK HERE www.studentbro.in

खण्ड – घ

(स्रोत आधारित प्रश्न) **4 × 3 = 12**

31. निम्नलिखित स्रोत को ध्यान से पढ़िए और नीचे दिए गए प्रश्नों के उत्तर लिखिए : **1 + 1 + 2 = 4**

बाघ सदृश पति

यह सारांश महाभारत के *आदिपर्वन्* से उद्धृत कहानी का है :

पांडव गहन वन में चले गए थे । थक कर वे सो गए; केवल द्वितीय पांडव भीम जो अपने बल के लिए प्रसिद्ध थे, रखवाली करते रहे । एक नरभक्षी राक्षस को पांडवों की मानुष गंध ने विचलित किया और उसने अपनी बहन हिडिम्बा को उन्हें पकड़कर लाने के लिए भेजा । हिडिम्बा भीम को देखकर मोहित हो गई और एक सुंदर स्त्री के वेष में उसने भीम से विवाह का प्रस्ताव किया, जिसे उन्होंने अस्वीकार कर दिया । इस बीच राक्षस वहाँ आ गया और उसने भीम को मल्ल युद्ध के लिए ललकारा । भीम ने उसकी चुनौती को स्वीकार किया और उसका वध कर दिया । शोर सुनकर अन्य पांडव जाग गए । हिडिम्बा ने उन्हें अपना परिचय दिया और भीम के प्रति अपने प्रेम से उन्हें अवगत कराया । वह कुंती से बोली : "हे महान् देवी, मैंने मित्र, बांधव और अपने धर्म का भी परित्याग कर दिया है और आपके बाघ सदृश पुत्र का अपने पति के रूप में चयन किया है... चाहे आप मुझे मूर्ख समझें अथवा अपनी समर्पित दासी, कृपया मुझे अपने साथ लें तथा आपका पुत्र मेरा पति हो ।"

अंततः युधिष्ठिर इस शर्त पर इस विवाह के लिए तैयार हो गए कि भीम दिनभर हिडिम्बा के साथ रहकर रात्रि में उनके पास आ जाएँगे । यह दंपति दिन भर सभी लोकों की सैर करते । समय आने पर हिडिम्बा ने एक राक्षस पुत्र को जन्म दिया जिसका नाम घटोत्कच रखा । तत्पश्चात माँ और पुत्र पाँडवों को छोड़कर वन में चले गए किंतु घटोत्कच ने यह प्रण किया कि जब भी पांडवों को उसकी ज़रूरत होगी वह उपस्थित हो जाएगा ।

Get More Learning Materials Here : CLICK HERE www.studentbro.in

SECTION – D

(Source Based Questions) **4 × 3 = 12**

31. Read the given source and answer the questions that follow : **1 + 1 + 2 = 4**

A Tiger-like Husband

This is a summary of a story from the *Adi Parvan* of the *Mahabharata* :

The Pandavas had fled into the forest. They were tired and fell asleep; only Bhima, the second Pandava, renowned for his prowess, was keeping watch. A man-eating rakshasa caught the scent of the Pandavas and sent his sister Hidimba to capture them. She fell in love with Bhima, transformed herself into a lovely maiden and proposed to him. He refused. Meanwhile, the rakshasa arrived and challenged Bhima to a wrestling match. Bhima accepted the challenge and killed him. The others woke up hearing the noise. Hidimba introduced herself, and declared her love for Bhima. She told Kunti: "I have forsaken my friends, my dharma and my kin; and good lady, chosen your tiger-like son for my man ... whether you think me a fool, or your devoted servant, let me join you, great lady, with your son as my husband."

Ultimately, Yudhisthira agreed to the marriage on condition that they would spend the day together but that Bhima would return every night. The couple roamed all over the world during the day. In due course Hidimba gave birth to a rakshasa boy named Ghatotkacha. Then the mother and son left the Pandavas. Ghatotkacha promised to return to the Pandavas whenever they needed him.

Get More Learning Materials Here : CLICK HERE www.studentbro.in

31.1 हिडिम्बा की संस्कृति पांडवों से किस प्रकार भिन्न थी ? **1**

31.2 कुंती ने भीम के लिए हिडिम्बा की याचना को क्यों स्वीकार किया ? **1**

31.3 इस घटना ने कुंती की दूरदर्शिता को कैसे सिद्ध किया ? **2**

32. निम्नलिखित स्रोत को ध्यान से पढ़िए और नीचे दिए गए प्रश्नों के उत्तर लिखिए : **1 + 1 + 2 = 4**

विशाल पहुँच वाली एक भाषा

संस्कृत के विषय में अलबिरुनी यह लिखता है :

यदि आप इस कठिनाई (संस्कृत भाषा सीखने की) से पार पाना चाहते हैं तो यह आसान नहीं होगा क्योंकि अरबी भाषा की तरह ही, शब्दों तथा विभक्तियों, दोनों में ही इस भाषा की पहुँच बहुत विस्तृत है। इसमें एक ही वस्तु के लिए कई शब्द, मूल तथा व्युत्पन्न दोनों, प्रयुक्त होते हैं और एक ही शब्द का प्रयोग कई वस्तुओं के लिए होता है, जिन्हें भली प्रकार समझने के लिए विभिन्न विशेषक संकेतपदों के माध्यम से एक दूसरे से अलग किया जाना आवश्यक है।

32.1 अलबिरुनी ने संस्कृत की तुलना अरबी से किस प्रकार की ? **1**

32.2 संस्कृत से अरबी में अनुवादित अलबिरुनी के कार्य का एक उदाहरण दीजिए। **1**

32.3 "संस्कृत को एक विशाल पहुँच वाली भाषा" कहे जाने के कारणों का विश्लेषण कीजिए। **2**

Get More Learning Materials Here : CLICK HERE www.studentbro.in

31.1 How was Hidimba's culture different from Pandavas ? **1**

31.2 Why did Kunti approve Hidimba's plea for Bhima ? **1**

31.3 How did this incident prove Kunti's far sightedness ? **2**

32. Read the given source and answer the questions that follow : **1 + 1 + 2 = 4**

A language with an enormous range

Al-Biruni described Sanskrit as follows :

If you want to conquer this difficulty (i.e. to learn Sanskrit), you will not find it easy, because the language is of an enormous range, both in words and inflections, something like the Arabic, calling one and the same thing by various names, both original and derivative, and using one and the same word for a variety of subjects, which, in order to be properly understood, must be distinguished from each other by various qualifying epithets.

32.1 How did Al-Biruni compare Sanskrit with Arabic ? **1**

32.2 Give an example of the work Al-Biruni translated in Arabic from Sanskrit. **1**

32.3 Analyse the reason of Sanskrit considered as a language with enormous range. **2**

Get More Learning Materials Here : CLICK HERE www.studentbro.in

33. निम्नलिखित स्रोत को ध्यानपूर्वक पढ़िए और नीचे दिए प्रश्नों के उत्तर लिखिए : **1 + 1 + 2 = 4**

पाँचवीं रिपोर्ट से उद्धृत

ज़मींदारों की हालत और ज़मीनों की नीलामी के बारे में पाँचवीं रिपोर्ट में कहा गया है :

राजस्व समय पर नहीं वसूल किया जाता था और काफ़ी हद तक ज़मीनें समय-समय पर नीलामी पर बेचने के लिए रखी जाती थीं। स्थानीय वर्ष 1203, तद्नुसार सन् 1796-97 में बिक्री के लिए विज्ञापित ज़मीन की निर्धारित राशि (जुम्मा) 28,70,061 सिक्का रु. थी और वह वास्तव में 17,90,416 रु. में बेची गई और 14,18,756 रु. की राशि जुम्मा के रूप में प्राप्त हुई। स्थानीय संवत 1204, तद्नुसार सन् 1797-98 में 26,66,191 सिक्का रु. के लिए ज़मीन विज्ञापित की गई 22,74,076 सिक्का रु. की ज़मीन बेची गई और क्रय राशि 21,47,580 सिक्का रु. थी। बाकीदारों में कुछ लोग देश के बहुत पुराने परिवारों में से थे। ये थे : नदिया, राजशाही, विशनपुर (सभी बंगाल के ज़िले) आदि के राजा... । साल दर साल उनकी जागीरों के टूटते जाने से उनकी हालत बिगड़ गई। उन्हें ग़रीबी और बरबादी का सामना करना पड़ा और कुछ मामलों में तो सार्वजनिक निर्धारण की राशि को यथावत बनाए रखने के लिए राजस्व अधिकारियों को भी काफ़ी कठिनाइयाँ उठानी पड़ीं।

33.1 इसे 'पाँचवीं रिपोर्ट' कहे जाने के कारण की जाँच कीजिए। **1**

33.2 ईंग्लैंड में ईस्ट इंडिया कंपनी की गतिविधियों पर बहस क्यों हुई ? **1**

33.3 इस रिपोर्ट की किन्हीं दो सीमाओं का विश्लेषण कीजिए। **2**

Get More Learning Materials Here : CLICK HERE www.studentbro.in

33. Read the following source and answer the questions that follow : **1 + 1 + 2 = 4**

From the Fifth Report

Referring to the condition of zamindars and the auction of lands, the Fifth Report stated :

The revenue was not realised with punctuality, and lands to a considerable extent were periodically exposed to sale by auction. In the native year 1203, corresponding with 1796-97, the land advertised for sale comprehended a *jumma* or assessment of *sicca* rupees 28,70,061, the extent of land actually sold bore a *jumma* or *assessment* of rupees 14,18,756 and the amount of purchase money *sicca* rupees 17,90,416. In 1204, corresponding with 1797-98, the land advertised was for *sicca* rupees 26,66,191, the quantity sold was for *sicca* rupees 22,74,076, and the purchase money *sicca* rupees 21,47,580. Among the defaulters were some of the oldest families of the country. Such were the rajahs of Nuddea, Rajeshaye, Bishenpore (all districts of Bengal), ... and others, the dismemberment of whose estates at the end of each succeeding year, threatened them with poverty and ruin, and in some instances presented difficulties to the revenue officers, in their efforts to preserve undiminished the amount of public assessment.

33.1 Examine the reason for calling it as a 'Fifth Report'. **1**

33.2 Why were activities of East India company closely debated in England ? **1**

33.3 Analyse any two limitations of this report. **2**

Get More Learning Materials Here : CLICK HERE www.studentbro.in

खण्ड – ङ

(मानचित्र आधारित प्रश्न) **5 × 1 = 5**

34.1 भारत के दिए राजनीतिक रेखा–मानचित्र पर उपयुक्त प्रतीकों के साथ निम्नलिखित को दर्शाइये और उनके नाम लिखिए :

I. उज्जयिनी – एक महाजनपद **1**

II. कालीबंगा – विकसित हड़प्पा पुरास्थल **1**

III. (a) पानीपत – मुगलों के नियंत्रण में एक क्षेत्र **1**

अथवा

(b) तंजावुर – मध्यकालीन साम्राज्य **1**

34.2 उसी रेखा–मानचित्र पर भारतीय राष्ट्रवादी आंदोलन के दो केन्द्रों को 'A' और 'B' के रूप में चिह्नित किया गया है, उन्हें पहचानिए और उनके पास खींची गई रेखाओं पर उनके सही नाम लिखिए। **2**

नोट : निम्नलिखित प्रश्न केवल प्र.स. 34 के स्थान दृष्टिबाधित परीक्षार्थियों के लिए हैं :

34.1 विकसित हड़प्पा काल के किन्हीं दो पुरास्थलों के नाम लिखिए। **2**

34.2 (a) मुगल साम्राज्य के अधीन किसी एक क्षेत्र का नाम लिखिए। **1**

अथवा

(b) विजयनगर साम्राज्य की राजधानी का नाम लिखिए। **1**

34.3 भारतीय राष्ट्रीय आंदोलन से संबंधित किन्हीं दो केन्द्रों का नाम लिखिए। **2**

Get More Learning Materials Here : CLICK HERE www.studentbro.in

SECTION – E

(Map Based Questions) **5 × 1 = 5**

34.1 On the given Political outline map of India, locate and label the following with appropriate symbols :

I. Ujjaiyini – A Mahajanpada **1**

II. Kalibanga – A matured Harappan Site **1**

III. (a) Panipat – A territory under the control of Mughals **1**

OR

(b) Thanjavur – An empire of the Medieval Period. **1**

34.2 On the same outline map, two places regarding the centre of the Indian National Movement have been marked as 'A' and 'B'. Identify them and write their correct names on the lines drawn near them. **2**

Note : The following questions are for the Visually Impaired Candidates only in lieu of Q. No. 34 :

34.1 Name any two Budhhist sites of the matured Harappan period. **2**

34.2 (a) Name any one territory under Mughal Empire. **1**

OR

(b) Name the capital of Vijayanagar Empire. **1**

34.3 Name any two centres related with Indian Nationalist Movement. **2**

Get More Learning Materials Here : CLICK HERE www.studentbro.in

Get More Learning Materials Here : CLICK HERE www.studentbro.in

यहाँ से काटें ---------- Cut Here ---------- यहाँ से काटें ---------- Cut Here ----------

प्रश्न सं. **34** के लिए मानचित्र

Map for Q. No. **34**

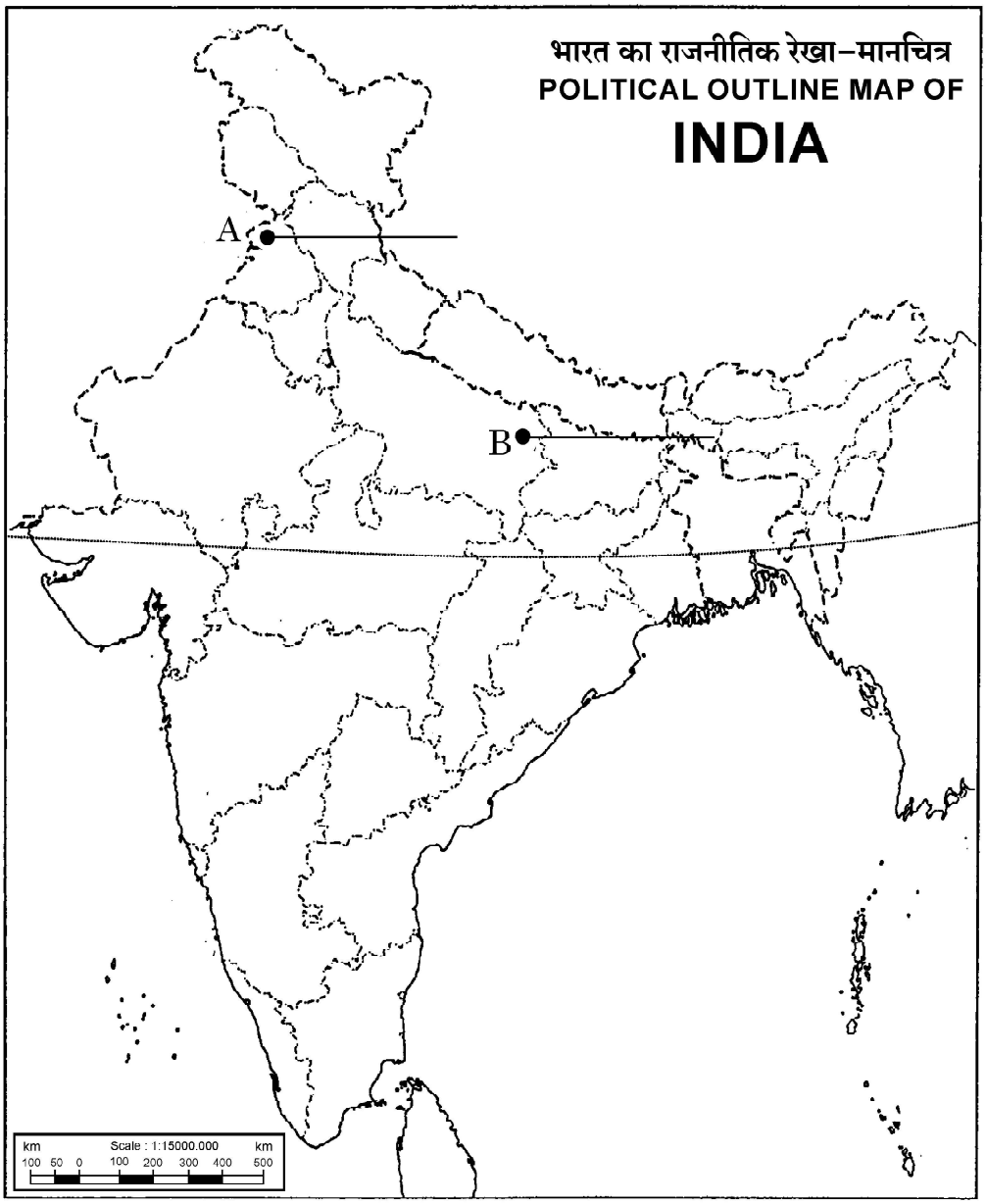

Get More Learning Materials Here : CLICK HERE www.studentbro.in

Get More Learning Materials Here : CLICK HERE www.studentbro.in

Marking Scheme
Strictly Confidential
(For Internal and Restricted use only)
Senior School Certificate Examination, 2023
SUBJECT: HISTORY (SUBJECT CODE (027) (PAPER CODE 61/2/1)

General Instructions: -

1	You are aware that evaluation is the most important process in the actual and correct assessment of the candidates. A small mistake in evaluation may lead to serious problems which may affect the future of the candidates, education system and teaching profession. To avoid mistakes, it is requested that before starting evaluation, you must read and understand the spot evaluation guidelines carefully.
2	**"Evaluation policy is a confidential policy as it is related to the confidentiality of the examinations conducted, Evaluation done and several other aspects. Its' leakage to public in any manner could lead to derailment of the examination system and affect the life and future of millions of candidates. Sharing this policy/document to anyone, publishing in any magazine and printing in News Paper/Website etc may invite action under various rules of the Board and IPC."**
3	Evaluation is to be done as per instructions provided in the Marking Scheme. It should not be done according to one's own interpretation or any other consideration. Marking Scheme should be strictly adhered to and religiously followed. **However, while evaluating, answers which are based on latest information or knowledge and/or are innovative, they may be assessed for their correctness otherwise and due marks be awarded to them. In class-X, while evaluating two competency-based questions, please try to understand given answer and even if reply is not from marking scheme but correct competency is enumerated by the candidate, due marks should be awarded.**
4	The Marking scheme carries only suggested value points for the answers These are in the nature of Guidelines only and do not constitute the complete answer. The students can have their own expression and if the expression is correct, the due marks should be awarded accordingly.
5	The Head-Examiner must go through the first five answer books evaluated by each evaluator on the first day, to ensure that evaluation has been carried out as per the instructions given in the Marking Scheme. If there is any variation, the same should be zero after delibration and discussion. The remaining answer books meant for evaluation shall be given only after ensuring that there is no significant variation in the marking of individual evaluators.
6	Evaluators will mark(√) wherever answer is correct. For wrong answer CROSS 'X" be marked. Evaluators will not put right (✓)while evaluating which gives an impression that answer is correct and no marks are awarded. **This is most common mistake which evaluators are committing.**
7	If a question has parts, please award marks on the right-hand side for each part. Marks awarded for different parts of the question should then be totaled up and written in the left-hand margin and encircled. This may be followed strictly.
8	If a question does not have any parts, marks must be awarded in the left-hand margin and encircled. This may also be followed strictly.
9	If a student has attempted an extra question, answer of the question deserving more marks should be retained and the other answer scored out with a note **"Extra Question"**.
10	No marks to be deducted for the cumulative effect of an error. It should be penalized only once.
11	A full scale of marks 80 (example 0 to 80/70/60/50/40/30 marks as given in Question Paper) has to be used. Please do not hesitate to award full marks if the answer deserves it.
12	Every examiner has to necessarily do evaluation work for full working hours i.e., 8 hours every day and evaluate 20 answer books per day in main subjects and 25 answer books per day in other subjects (Details are given in Spot Guidelines).
13	Ensure that you do not make the following common types of errors committed by the Examiner in the past:- ● Leaving answer or part thereof unassessed in an answer book. ● Giving more marks for an answer than assigned to it. ● Wrong totaling of marks awarded on an answer. ● Wrong transfer of marks from the inside pages of the answer book to the title page. ● Wrong question wise totaling on the title page.

Get More Learning Materials Here : CLICK HERE www.studentbro.in

	● Wrong totaling of marks of the two columns on the title page. ● Wrong grand total. ● Marks in words and figures not tallying/not same. ● Wrong transfer of marks from the answer book to online award list. ● Answers marked as correct, but marks not awarded. (Ensure that the right tick mark is correctly and clearly indicated. It should merely be a line. Same is with the X for incorrect answer.) ● Half or a part of answer marked correct and the rest as wrong, but no marks awarded.
14	While evaluating the answer books if the answer is found to be totally incorrect, it should be marked as cross (X) and awarded zero (0)Marks.
15	Any un assessed portion, non-carrying over of marks to the title page, or totaling error detected by the candidate shall damage the prestige of all the personnel engaged in the evaluation work as also of the Board. Hence, in order to uphold the prestige of all concerned, it is again reiterated that the instructions be followed meticulously and judiciously.
16	The Examiners should acquaint themselves with the guidelines given in the "**Guidelines for spot Evaluation**" before starting the actual evaluation.
17	Every Examiner shall also ensure that all the answers are evaluated, marks carried over to the title page, correctly totaled and written in figures and words.
18	The candidates are entitled to obtain photocopy of the Answer Book on request on payment of the prescribed processing fee. All Examiners/Additional Head Examiners/Head Examiners are once again reminded that they must ensure that evaluation is carried out strictly as per value points for each answer as given in the Marking Scheme.

Get More Learning Materials Here : CLICK HERE www.studentbro.in

Set: 61/2/1

MARKING SCHEME-2023

HISTORY (027) MM: 80

S.NO.	Value Points	Page No.	Marks
	SECTION A		
	(Multiple Choice Type Questions)		21x1=21
1	D - Vakataka	40-42	1
2	D – iii and iv	1-3	1
3	C - Maurya, Shakas and Guptas	50-52	1
4	A-Harmika For visually impaired B - Sarnath	96-97 96	1
5	B - Portugal	176	1
6	D - Amir Khusro was the prominent one from this sect	157	1
7	C - This name was derived from the local mother Goddess named pampa devi	170	1
8	A - i-a , ii- c, iii- b, iv- d	214	1
9	C - III, IV, I and II	258,274,276, 278	1
10	C - Wajid Ali shah	296,297	1
11	B - Hansa Mehta	422	1
12	A - Both (A) and (R) are correct and (R) is the correct explanation of (A)	355	1
13	A - Zarathrustra - Iran	84	1
14	B - Khetri	12	1
15	A- The early vedic traditon was compiled between BCE 1000 to 1600 CE	84	1
16	C- a-2, b-3,c-4,d-1	144,116,168	1
17	C- Bihar- Kunwar singh	292	1
18	A- II, III and IV	218	1
19	A- (A) and (R) are correct and (R) is the correct explanation of (A)	260	1
20	B- Jawaharlal Nehru	409	1
21	B- Domingo Paes	176	1
	SECTION B		6x3=18
Q.22.	**"Mohenjo-Daro was a planned Urban Centre." Support the statement with suitable arguments.**		
Ans.	(i)Mohenjo-Daro had the Citadel and the Lower Town	5-8	**3**

Get More Learning Materials Here : CLICK HERE www.studentbro.in

	(ii)The Citadel was walled and was constructed on mud brick platforms.		
	(iii)The Lower Town was also walled.		
	(iv)Signs of planning include bricks of a standardised ratio.		
	(v)One of the most distinctive features of Harappan citieswas the carefully planned drainage system.		
	(vi)Roads and streets were laid out along an approximate“grid” pattern, intersecting at right angles.		
	(vii)Streets with drains were laid out first and then housesbuilt along them.		
	(viii)If domestic waste water had to flow into the street drains, every house needed to have at least one wall along a street.		
	(ix)The Lower Town buildings were centred on a courtyard, with rooms on all sides.		
	(x)The courtyard was probably the centre of activities such as cooking and weaving.		
	(xi)There were no windows in the walls along the groundlevel.		
	(xii)The main entrance does not give a direct view of theinterior or the courtyard.		
	(xiii)Every house had its own bathroom paved with bricks, with connected drains. Some houses have remains of staircases to reach a second storey or the roof.		
	(xiv)Many houses had wells, often in a room that could bereached from the outside.		
	(xv)According to Scholars the total number of wells in Mohenjo-Daro was about 700.		
	(xvi)Any other relevant point.		

Get More Learning Materials Here : CLICK HERE www.studentbro.in

	Any three points to be explained.		
Q.23 (a)	**Describe the main teachings of Buddhism.**		**3**
Ans.	Teachings of Buddhism.	Pg.91-92	
	(i)The world is transient (anicca) and constantly changing.		
	(ii)It is also soulless (anatta) as there is nothing permanent or eternal in it.		
	(iii)Within this transient world, sorrow (dukkha) is intrinsic to human existence.		
	(iv)It is by following the path of moderation between severe penance and self-indulgence that human beings can come out of these worldly troubles.		
	(v)The Buddha regarded the social world as the creationof humans rather than of divine origin.		
	(vi)He advised all to be humane and ethical towards common people. Individual effort was expected to transform social relations.		
	(vii)The Buddha emphasised individual agency and righteous action as the means to escape from the cycle of rebirth and attain self-realisation.		
	(viii)Any other relevant point.		
	Any three points to be described.		
	OR		
(b)	**Describe the teachings of Jainism**		**3**
Ans.	(i)The important idea in Jainism is that the entireworld is animated: even stones, rocks and water have life.	Pg. 88	
	(ii)Non-injury to living beings, especially to humans, animals, plants and insects, is central to Jainism.		
	(iii)In fact the principle of ahimsa, has left its mark on Indian thinking.		
	(iv)The cycle of birth and rebirth is shaped through karma.		

Get More Learning Materials Here : CLICK HERE www.studentbro.in

	(v)Asceticism and penance are required to free oneself from the cycle of karma.		
	(vi)This can be achieved only by renouncing the world.		
	(vii)Any other relevant point.		
	Any three points to be described.		
24.	**Kabir is known as one of the saints whose philosophy has greatly influenced the Bhakti movement. Justify the statement with suitable points.**		**3**
Ans.	Kabir is known as one of the saints whose philosophy has greatly influenced the Bhakti movement because. (i) Kabir's mystical experiences are many to describe the Ultimate Reality.	Pg. 160-162	
	(ii)He described the Ultimate Reality as Allah, Khuda,Hazrat and Pir.		
	(iii)He also used terms drawn from Vedantic traditions, Alakh (the unseen), Nirakar (formless), Brahman, Atman, etc.		
	(iv)Other terms with mystical connotations such as Shabda (sound) or Shunya (emptiness) were drawn from yogic traditions.		
	(v)Diverse and sometimes conflicting ideas are expressedin his poems.		
	(vi) Some poems draw on Islamic ideas and use monotheism.		
	(vii)He used the Sufi concept of love to express the Hindu practice of Nam-simaran (remembrance of God's name).		
	(viii)Kabir was and is to the present a source of inspiration for those who questioned entrenched religious and social institutions, ideas and practices in their search for the Divine.		
	(ix)The verses attributed to Kabir use the words Guru andSatguru.		

Get More Learning Materials Here : CLICK HERE www.studentbro.in

	(x)Verses ascribed to Kabir have been compiled in three distinct but overlapping traditions. The Kabir Bijak is preserved by the Kabir panth in Varanasi and in Uttar Pradesh ; the Kabir Granthavali is associated with the Dadupanth in Rajasthan, and many of his compositions are found in the Adi Granth Sahib.		
	(xi)Kabir's poems have survived in several languages and dialects; and some are composed in the special language of nirguna poets, the sant bhasha. Others, known as ulatbansi (upside-down sayings), are written in a form in which everyday meanings are inverted.		
	(xii)Any other relevant point.		
	Any three points to be explained.		
25. (a)	**How Revenue from the land was the economic mainstay of the Mughal Empire? Explain with examples.**		**3**
Ans.	Revenue from the land the economic mainstay of the Mughal Empire: (i)Revenue from the land was the economic mainstay ofthe Mughal Empire.	Pg. 213	
	(ii)Mughal State had an administrative apparatus to ensure control over agricultural production, and to fix and collect revenue from its rapidly expanding empire.		
	(iii)The office of the diwan was responsible for supervisingthe fiscal system of the empire.		
	(iv)There were revenue collectors called the amil-guzar orrecord keepers.		
	(v)The Mughal State tried to first acquire specific information about the extent of the agricultural lands in the empire and what these lands produced before fixing the burden of taxes on people.		
	(vi)The land revenue arrangements consisted of two stages – the Jama and the Hasil.		

Get More Learning Materials Here : CLICK HERE www.studentbro.in

	(vii)The Jama was the amount assessed, and Hasil was theamount collected.		
	(viii)One third of the produce was collected as revenue bythe State.		
	(ix)Both cultivated and cultivable lands were measured in each province and classified into categories of good, middling and bad.		
	(x)The produce of all the categories of land were added and the third of this represents the medium produce and one-third part of which was exacted as the Royal dues.		
	(xi)The amil-guzar or revenue collector was ordered by Akbar that while he should attempt to make cultivators pay in cash, the option of payment in kind was also to be kept open.		
	(xii)They devised ways to collect in kind like kankut, batai or bhaoli and khet-batai.		
	(xiii)The Mughal State encouraged peasants to cultivate jins-i-kamil (literally, perfect crops) such as cotton and sugarcane as they brought in more revenue.		
	(xiv)Any other relevant point.		
	Any three points to be explained.		
	OR		
25. (b)	**Explain the role of village panchayats in theMughal rural society?**		**3**
Ans.	The role of village panchayat in Mughal rural society was very important because: (i)The village panchayat was an assembly of elders, usually important people of the village with hereditary rights over their property.	Pg202-203	
	(ii)In mixed-caste villages, the panchayat was usually aheterogeneous body.		

Get More Learning Materials Here : CLICK HERE www.studentbro.in

	(iii)An oligarchy, the panchayat represented various castes and communities in the village, though the village menial-cum-agricultural worker was unlikely to be represented there. The decisions made by these panchayats were binding on the members.		
	(iv)Headmen held office as long as they enjoyed the confidence of the village elders, failing which they could be dismissed by them. The chief function of the headman was to supervise the preparation of village accounts, assisted by the accountant or patwari of the panchayat		
	(v)The panchayat derived its funds from contributions made by individuals to a common financial pool.		
	(vi)Expenses for community welfare activities such as tiding over natural calamities (like floods), were also met from these funds.		
	(vii)Often these funds were also deployed in construction of a bund or digging a canal which peasants usually could not afford to do on their own.		
	(viii)One important function of the panchayat was to ensure that caste boundaries among the various communities inhabiting the village were upheld.		
	(ix)One of the duties of the village headman was to oversee the conduct of the members of the village community "chiefly to prevent any offence against their caste.		
	(x)Panchayats also had the authority to levy fines and inflict more serious forms of punishment like expulsion from the community. The latter was a drastic step and was in most cases meted out for a limited period.		
	(xi)In addition to the village panchayat each caste or jati in the village had its own jati panchayat. These panchayats wielded considerable power in rural society.		

Get More Learning Materials Here : CLICK HERE www.studentbro.in

	(xii)Archival records from western India– notably Rajasthan and Maharashtra – contain petitions presented to the panchayat complaining about extortionate taxation or the demand for unpaid labour (begar) imposed by the "superior" castes or officials of the state. These petitions were usually made by villagers, from the lowest rungs of rural society.		
	(xiii)Any other relevant point.		
	Any three points to be explained.		
26.	**The rebels of 1857 gave emphasis on the vision of unity. Explain with examples.**		**3**
Ans.	The rebels of 1857 gave emphasis on the vision of unity: (i)The vision of unity was clearly visible in the proclamations and ishtahars.	Pg.301-303	
	(ii)For example, the Azamgarh Proclamation of 25th August, 1857.		
	(iii)The rebels tried to get the support of all sections ofthe society irrespective of their caste and creed.		
	(iv)They presented the memories of the pre-BritishHindu-Muslim past.		
	(v)The proclamation issued by Bahadur Shah appealedto the people to join the fight under the standards of both Muhammad and Mahavir.		
	(vi)Rebels declared that the British policies dispossessed landlords, peasants, weavers, artisans, Indian sepoys.		
	(vii)They proclaimed to reject everything associated withBritish rule.		
	(viii)The proclamations expressed the widespread fear that they destroyed their religion by converting them into Christianity.		
	(ix)They condemned the British for the annexations they had carried out and the treaties they had broken.		

Get More Learning Materials Here : CLICK HERE www.studentbro.in

	(x)They wanted to restore the previous life and livelihood to be secure.		
(xi)	Any other relevant point.		
	Any three points to be explained.		
27.	**Explain the arguments given in favour of strong centre in the Constituent Assembly.**		**3**
Ans.	Following arguments in constitutionalassembly given in favour of strong centre (i)Issue of division of power of the government at theCentre and at State level was intensely debated.	Pg.423-424	
	(ii)Draft Constitution provided three lists of subjects : Union List – Union Government can make laws on it. State List – State Government can make laws on it . Concurrent List – Both Union and State Government can make laws on listed items.		
	(iii)In India, Union Government was made more powerful so that it could ensure peace, security and coordinate on the matters of vital interest.		
	(iv)Article 356 gave the Centre the power to take over aState administration on the recommendation of the Governor.		
	(v)Some taxes such as land and property taxes, sales tax and tax collected by the State.		
	(vi)There were debates on powers of Centre and State. K. Santhanam from Madras said reallocation of powers was necessary, not only to strengthen the State but also the Centre. He said if the Centre is overburdened with responsibilities, it could not function properly. So it is important that some powers should be transferred to the State.		

Get More Learning Materials Here : CLICK HERE www.studentbro.in

	(vii)He warned against excessive centralized power in theconstitution.		
	(viii)Many leaders like Jawaharlal Nehru, B.R. Ambedkar, Gopalaswami Ayyangar, Balakrishna Sharma, etc. advocated for a strong Centre.		
	(ix)Ambedkar had declared that he wanted a strong andunited Centre much stronger.		
	(x)Gopalaswami Ayyangar declared that the Centre should be made as strong as possible.		
	(xi)Balakrishna Sharma from United Province reasoned at length that only a strong Centre could plan for well-being of the country, mobilise the available resources, establish proper administration and defend the country against aggression.		
	(xii)Any other relevant point to be evaluated as a whole.		
SECTION C			
Long Answer Type Questions			3x8=24
28. (a)	**How were inscriptions of Maurya period deciphered? Explain the limitations of epigraphy.**		*2+6=8*
Ans.	Methods of deciphering inscriptions of Maurya period and limitation of inscriptions use as historical source (i)James Prinsep, an officer in the mint of the East India Company, deciphered Brahmi and Kharosthi, two scripts used in the earliest inscriptions.	Pg.28,46,47	
	(ii)James Prinsep matched the inscriptions in terms ofcontent, style, language and paleography.		
	(iii)He also discovered that Asoka is the name of the ruler and devanampiya and piyadassi are titles used for Asoka in many inscriptions.		
	(iv)He noted that Asoka, Devanampiya and Piyadasi are different names of the same ruler.		

Get More Learning Materials Here : CLICK HERE www.studentbro.in

	(v)Any other relevant point.		
	Any two points to be explained.		
	The limitations of Inscriptional Evidence : (i)There are technical limitations in studying the Inscriptions.		
	(ii)In some Inscriptions letters are very faintly engraved.		
	(iii)Some Inscriptions are damaged.		
	(iv)In some Inscriptions letters are missing.		
	(v)Reconstructions are uncertain.		
	(vi)It is not easy to be sure about the exact meaning ofthe words used in inscriptions.		
	(vii)Several thousand inscriptions were made but only some hundreds have been discovered.		
	(viii)All are not deciphered, published and translated.		
	(ix)Politically and economically significant matters are recorded in inscriptions but routine agricultural practices and the joys and sorrows of daily existence are not found in inscriptions.		
	(x)Any other relevant point.		
	Any six points to be explained.		
	OR		
28. (b)	**How do historians cone to know about the Mauryas? Explain the administrative structure of the Mauryan Empire.**		*4+4=8*
Ans.	Sources is to know about Mauryan period and administrative structure of Mauryan Empire: (i) Sources include archaeological finds, especiallysculptures, buildings, monasteries, etc.	Pg.32-34	
	(ii)The account of Megasthenes called Indica , which survives in fragments.		
	(iii) The Arthashastra, composed by Kautilya.		

Get More Learning Materials Here : CLICK HERE www.studentbro.in

	(iv) Later Buddhist, Jaina and Puranic literature.		
	(v) Sanskrit literary works have been written about theMauryas.		
	(vi) The Inscriptions of Asoka on rocks and pillars.		
	(vii) Any other relevant point.		
	Any four points to be explained.		
	Administrative structure of the Mauryan Empire : (i) There were five major political centres in the empire– the capital Pataliputra and the provincial centres of Taxila, Ujjayini, Tosaliand Suvarnagiri, all mentioned in Asokan Inscriptions.	Pg.32-34	
	(ii) Administrative control was strongest in areas aroundthe capital and the provincial centres.		
	(iii) These centres were carefully chosen, both Taxila and Ujjayini being situated on important long-distance trade routes.		
	(iv) There was a committee with six subcommittees for coordinating military activity.		
	(v) Of these, one subcommittee looked after the navy, the second managed transport and provisions, the third was responsible for foot-soldiers, the fourth for horses, the fifth for chariots and the sixth for elephants.		
	(vi) Asoka also tried to hold his empire together by propagating dhamma, the principles of which were simple and universally applicable.		
	(vii) Special officers, known as the Dhamma Mahamatta,were appointed to spread the message of dhamma.		
	(viii) Asoka appointed Pativedakas to collect people's needs and report to the king directly.		
	(ix) Any other relevant point.		
	Any four points to be explained.		

Get More Learning Materials Here : CLICK HERE www.studentbro.in

29. (a)	**Analyze the features of the sacred centre of Vijayanagara Empire.**		**8**
Ans.	**Main features of the sacred centreof Vijayanagara Empire.** (i)Dedicated to the principal deity Vitthala, a formof Vishnu generally worshipped in Maharashtra.	Pg.184 to 188	
	(ii)It is designed as a Chariot.		
	(iii)It had structures of immense scale like gopurams or royal gateways that often dwarfed the towers on the central shrines and signalled the presence of the temple from a great distance.		
	(iv)It has mandapas or pavilions.		
	(v)The chariot streets extended from the temple gopuram in a straight line, paved with stone slabs and lined with pillared pavilions in which merchants set up their shops.		
	(vi)Any other relevant point.		
	Features of Virupaksha temple : (i)Virupaksha was the guardian of Vijayanagara. He was a form of Shiva.		
	(ii)Existenceof Shrines like Virupaksha and Pampadevi. Vijayanagara rulers claim that they rule on behalf of the God Virupakasha.		
	(iii)All Royal orders were signed as Shri Virupakasha.		
	(iv) Rulers indicate their closelink with the God Virupakasha.		
	(v)Kings visit to the temples was treated as grand occasion.		
	(vi)The temple was a centre of learning.		
	(vii)The rulers granted land and resources for the maintenance of temples.		

Get More Learning Materials Here : CLICK HERE www.studentbro.in

	(viii)Sculpture of the rulers was displayed in the temples.		
	(ix)Raya Gopuram.		
	(x)Mandapas with Carved pillars.		
	(xi)Gateways.		
	(xii)Programmes of music, dance, drama, etc. wereorganized.		
	(xiii)Celebration of the marriage of deities.		
	(xiv)Any other relevant point.		
	Any four points from each.		
	OR		
29.(b)	**Examine the architectural and ritual features of Mahanavmi dibba.**		**8**
Ans.	**The architectural and ritual features of Mahanavmi dibba:** (i)It was a distinctive structure in the area.	Pg.180,188	
	(ii)It was an impressive platform.		
	(iii)The entire complex is surrounded by high double walls with a street running between them.		
	(iv)The audience hall was a high platform with slots forwooden pillars at close and regular intervals.		
	(v)It had a staircase going up to the second floor.		
	(vi)It is not very clear what the hall was used for.		
	(vii)Mahanavami dibba was a massive platform rising from a base of about 11,000 sq. ft. to a height of 40 ft.		
	(viii)There is evidence that it supported a wooden structure. The base of the platform is covered with relief carvings.		
	(ix)Any other relevant point.		
	Rituals associated with the Mahanavami Dibba : (i) Probably coincides with the day Mahanavmi-Dussehra.		

Get More Learning Materials Here : CLICK HERE www.studentbro.in

	(ii)The kings of Vijayanagara displayed their prestige,power and suzerainty.		
	(iii)The ceremonies on this occasion included worship of the image, worship of the state horse, the sacrifice of buffaloes and other animals.		
	(iv)Dances, wrestling matches and processions of caparisoned horses, elephants, chariots and soldiers took place.		
	(v)The kings and his guests were give ritual presentations by the chief nayakas and subordinate kings.		
	(vi)The ceremonies were imbued with deep symbolic meaning.		
	(vii)Any other relevant point.		
	Any four points from each section.		
30.(a)	**How did Salt Satyagraha of Gandhiji become the all-India campaign in opposition to the British? Explain with examples.**		**8**
Ans.	Salt Satyagraha of Gandhiji become the all-India campaign in opposition to the British because	Pg.36	
	(i)In 1930, Mahatma Gandhi announced to lead a march to break one of the most unpopular laws in British India, which gave the State a monopoly in the manufacture and sale of salt.		
	(ii)It was Gandhiji's tactical wisdom, as salt is used in every Indian household yet people were forbidden from making salt even for domestic use, compelling them to buy it from shops at a high price.		
	(iii)By making Salt Law his target, Gandhiji mobilised awider discontent against British rule.		
	(iv)On 12th March, 1930, Gandhiji started his march from Sabarmati and reached Dandi three weekslater.		

Get More Learning Materials Here : CLICK HERE www.studentbro.in

	(v)Gandhiji gave speeches at the villages en route wherein he called upon local officials to leave government jobs and join the freedom struggle.		
	(vi)He appealed for the abolition of untouchability and union of Hindu, Muslims, Parsees and Sikhs for Swaraj in real sense.		
	(vii)Parallel Salt Marches were being conducted in otherparts of the country.		
	(viii)Across large parts of India, peasants breached theforest laws.		
	(ix)Towns factory workers went on strike.		
	(x)Lawyers boycotted British courts.		
	(xi)Students refused to attend government-run educational institutions and many government officials resigned for the nationalist cause.		
	(xii)The March was significant because it was widely covered by the European and American press.		
	(xiii)It was the first nationalist activity in which womenparticipated in large numbers.		
	(xiv)Any other relevant point.		
	(To be assessed as a whole)		
	OR		
30.(b)	**As a consequence of the Non-Cooperation Movement the British Raj was shaken to its foundation for the first time since the Revolt of 1857. Explain the statement with examples.**		**8**

Get More Learning Materials Here : CLICK HERE www.studentbro.in

Ans.	As a consequence of the Non-Cooperation Movement the British Raj was shaken to its foundations for the first time since the Revolt of 1857 because: (i)Gandhiji coupled Non-Cooperation with Khilafat and adjoined Hindus and Muslims to end colonial rule.	Pg.349 – 351	
	(ii)These movements unleashed a surge of popular action that was altogether unprecedented in colonial India.		
	(iii)Indians did not cooperate with government at any level.		
	(iv)Boycott of schools, colleges and law courts.		
	(v)National schools, colleges were opened.		
	(vi)Non-payment of taxes.		
	(vii)Renunciation of titles and voluntary association withthe government.		
	(viii)This movement changed the course of Indian history.		
	(ix)Poor peasants, workers, students, lawyers and industrialists joined the movement.		
	(x)Hindus, Muslims, Parsees and Sikhs were told to unite.		
	(xi)Thousands of Volunteers joined for the cause.		
	(xii)Many officials resigned from their posts.		
	(xiii)Meetings were attended by all sections of people.		
	(xiv)Women participated in large numbers.		
	(xv)It was training for self-rule.		
	(xvi)Any other relevant point.		
	SECTION D		
	Source Based Questions		*4x3=12*
(31.1)	**How was Hidimba's culture different from Pandavas?**		**1**

Get More Learning Materials Here : CLICK HERE www.studentbro.in

Ans.	(i)Hidimba belonged to Rakshasa clan who were man eaters and beyond the four varnas.	Pg. 65	
	(ii)Any other relevant point.		

Get More Learning Materials Here : CLICK HERE www.studentbro.in

(31.2)	**Why did Kunti approve Hidimba's plea from Bhima?**		**1**
Ans.	(i)Kunti approved Hidimba's plea on the condition that Bhima would spend the day with Hidimba but would return at night to the Pandavas.	Pg.65	
	(ii)Any other relevant point.		
(31.3)	**How did this incident prove Kunti's far sightedness?**		**2**
Ans.	(i)Kunti was a farsighted person who knew that Hidimba and her child would be a great help in theirneed.	Pg.124	
	(ii)Same thing happened – Ghatotkacha promised to return to the Pandavas when they needed him.		
	(iii)Any other relevant point.		
(32.1)	**How did Al-Biruni compare Sanskrit with Arabic?**		**1**
Ans.	(i) According to Al-Biruni, Sanskrit and Arabic had anenormous range both in words and inflections.	Pg. 124	
	(ii) Original and derivative versions in both the languages.		
	(iii) Any other relevant point.		
	Any one point.		
(32.2)	**Give an example of the kind of work he translated in to Arabic from Sanskrit.**		**1**
Ans.	He translated works on astronomy, mathematics and medicine into Arabic.		
(32.3)	**Analyse the reason of Sanskrit considered as a language with enormous range?**		**2**
Ans.	(i) Because the language is of an enormous range both in wods and inflections.		
	(ii) Calling one and the same thing by various names, both original and derivative, and using the same word for a variety of subjects in order to properly understood, must be distinguished from each other by various qualifying epithets.		

Get More Learning Materials Here : CLICK HERE www.studentbro.in

(33.1)	**Examine the reason for calling it as a Fifth Report.**		**1**
Ans	(i) It was the fifth of a series of reports on the administration and activities of the East India Company in India.	Pg. 263	
	(ii) Any other relevant point.		
(33.2)	**Why were the activities of the East India Company closely watched and debated in England?**		**1**
(33.2)	(i) Groups in Britain were opposed to the monopoly that the East India Company had over trade with India and China.	Pg. 264	
	(ii) These groups wanted a revocation of the Royal Charter that gave the Company this monopoly.		
	(iii) An increasing number of private traders wanted ashare in the Indian trade.		
	(iv) The Industrialists of Britain were keen to open up the Indian market for British manufactures. Many political groups argued that the conquest of Bengal was benefiting only the East India Company but not the British nation as a whole.		
	(v) Information about Company misrule and maladministration was hotly debated in Britain and incidents of the greed and corruption of Company officials were widely publicised in the Press.		
	(vi) Any other relevant point.		
	Any one point.		
(33.3)	**Analyze any two limitations of this report?**		**2**
Ans.	(i) It ran into 1002 pages, of which over 800 pages were appendices that reproduced petitions of zamindars and ryots, reports of collectors from different districts, statistical tables on revenue returns, and notes on the revenue, and judicial administration of Bengal and Madras (present-day Tamil Nadu)written by officials.		

Get More Learning Materials Here : CLICK HERE www.studentbro.in

	(ii) Intent on criticising the maladministration of the company, the Fifth Report exaggerated the collapseof traditional zamindari power.		
	(iii) It overestimated the scale on which zamindars were losing their land.		
	(iv) Any other relevant point.		
SECTION E			
Map Skill Based Question			**5**
(34.1)	On the given political map of India, locate and label the following with appropriate symbols :		
	(i) Ujjayini : A Mahajanpad – Madhya Pradesh		1
	(ii) Kalibangan : Indus Valley Site – Rajasthan		1
	(iii) (a) Panipat : Territory under the control of Mughals		1
OR			
	(iii) (b) Thanjavur : An empire of 14th to 18th century.		1
See Attached Map			
(34.2)	**On the same outline map, two places have been marked as 'A and B, as the centres of the Indian Nationalist movement. Identify them and write their correct names on the lines drawn near them.**		**1+1=2**
See Attached Map			
Note : The following questions are for the Visually Impaired Candidates, only in lieu of Q. No. 34 :			
(34.1)	Mention any two sites of the matured Harrapan period./Budhhist sites Harappa, Banawali, Kalibangan, Balakot, Rakhigarhi, Dholavira, Nageshwar, Lothal, Mohenjo-Daro, Chanhu-Daro, Kot Diji – Any two / BUDDHIST SITES: Lumbini, Bodh Gaya, Sanchi, Shravasti, Sarnath, Kusinagara – (Any two.)		2
(34.2)	Mention any one territory under Mughal Empire :		1

Get More Learning Materials Here : CLICK HERE www.studentbro.in

(a)	Delhi, Agra, Panipat, Amber, Ajmer, Lahore, Goa. (Any one.)		
	OR		
(b)	Name the capital of Vijayanagara Empire. - Vijayanagara		1
(34.3)	Mention any two centres related with Indian National Movement. Important centres of the National Movement : Champaran, Kheda, Ahmedabad, Banaras, Amritsar, Chauri Chaura, Lahore, Bardoli, Dandi, Bombay (Quit India Resolution), Karachi. – (Any two.)		2

Get More Learning Materials Here : CLICK HERE www.studentbro.in

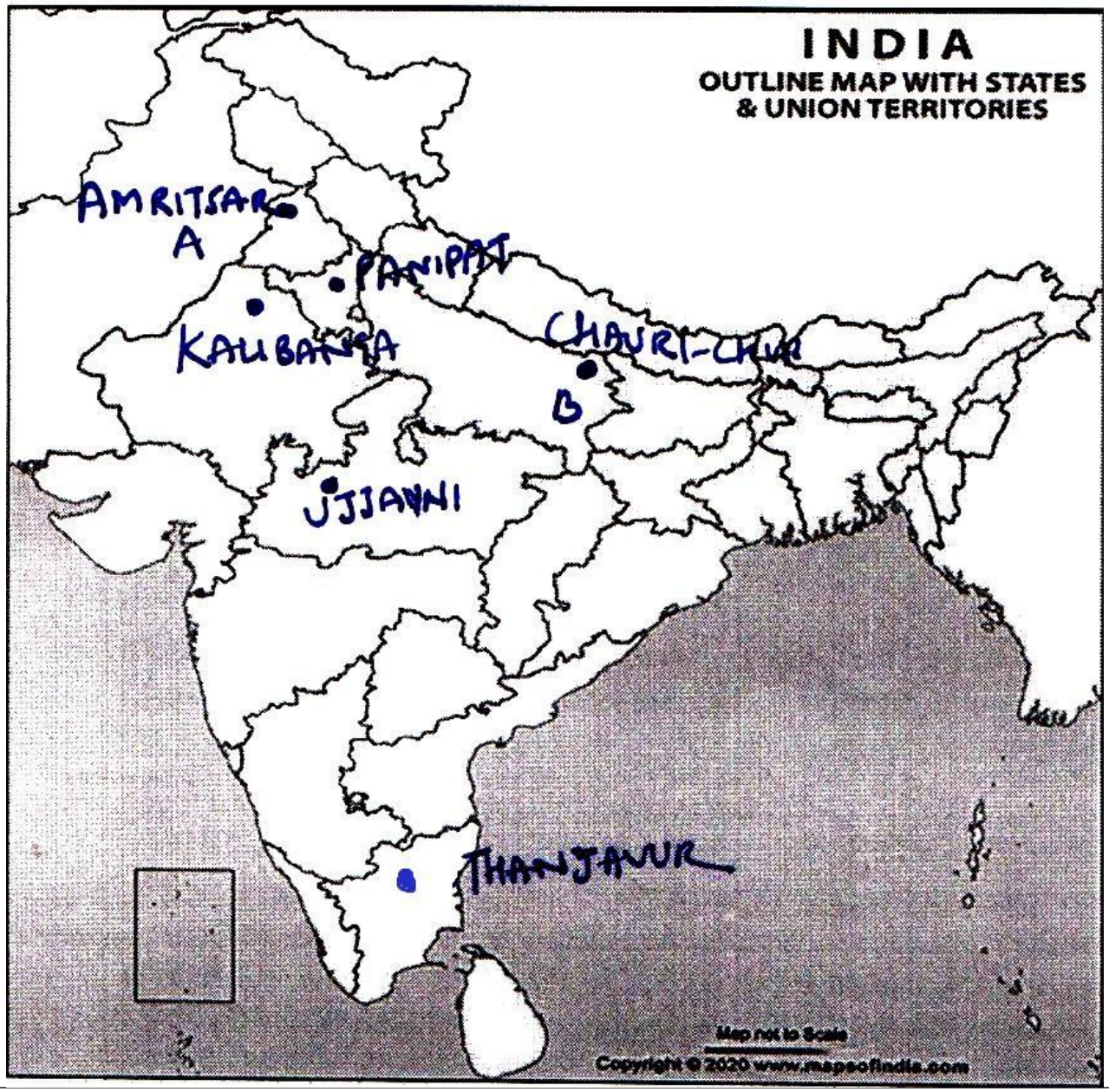

Get More Learning Materials Here : CLICK HERE www.studentbro.in